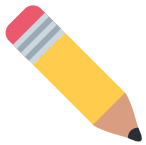
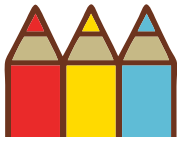

Pokoloruj koła i rozwiąż działania.

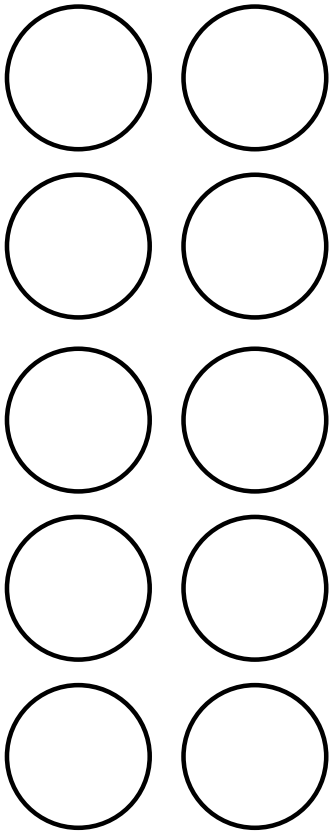

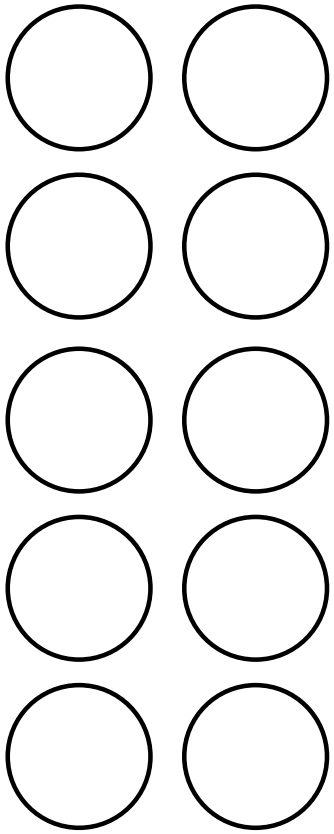

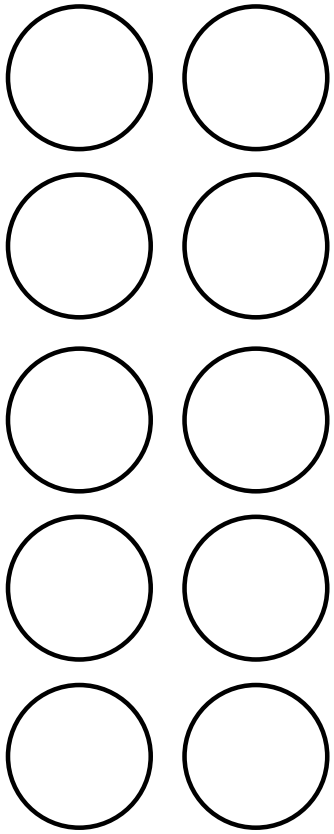

1+1= ☐ **2+1=** ☐ **2+2=** ☐

Pokoloruj koła i rozwiąż działania.

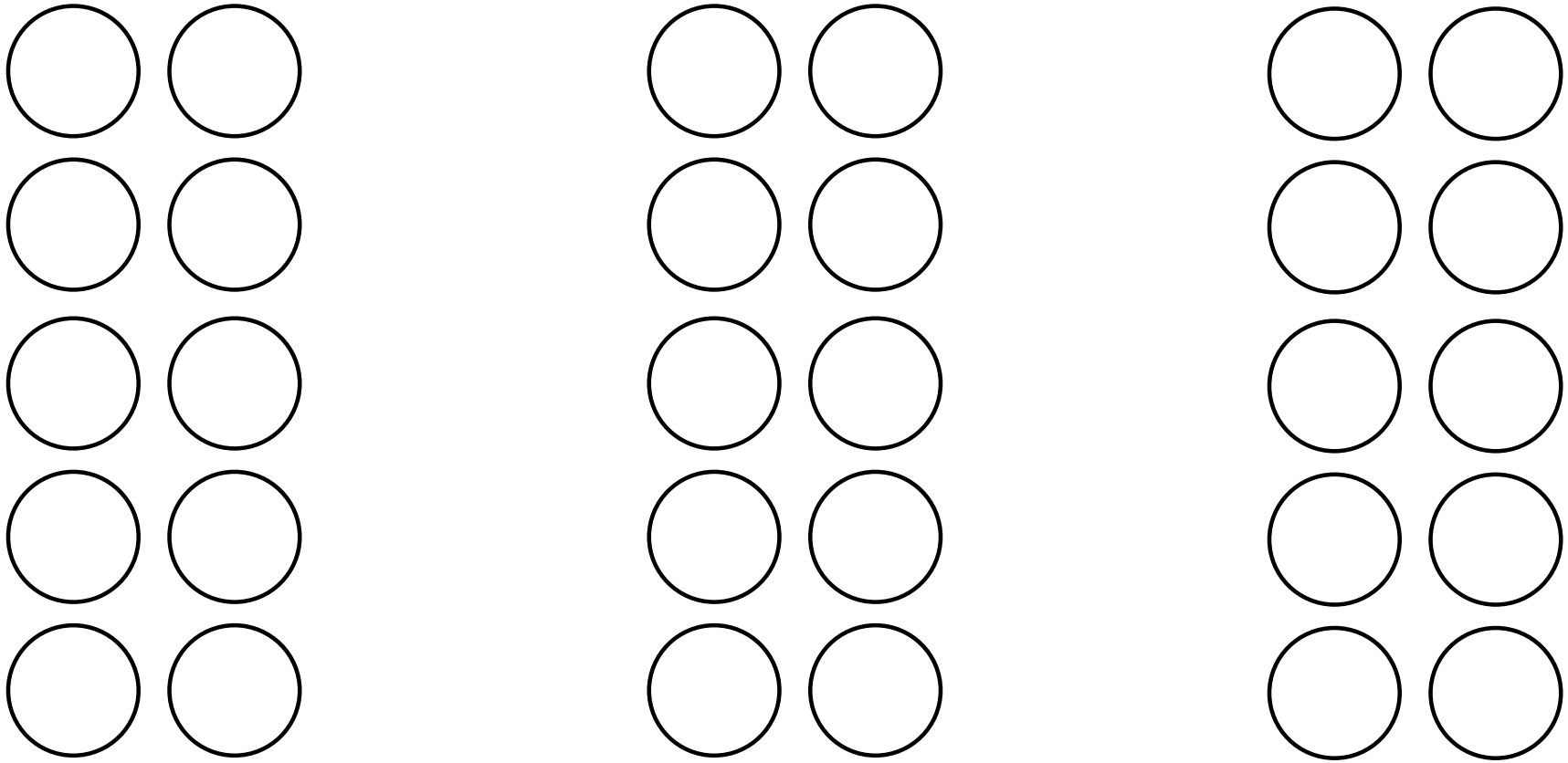

2+3= ☐ **3+1=** ☐ **3+3=** ☐

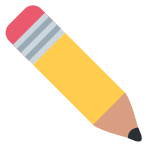
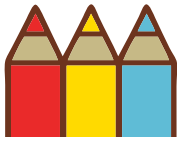

Pokoloruj koła i rozwiąż działania.

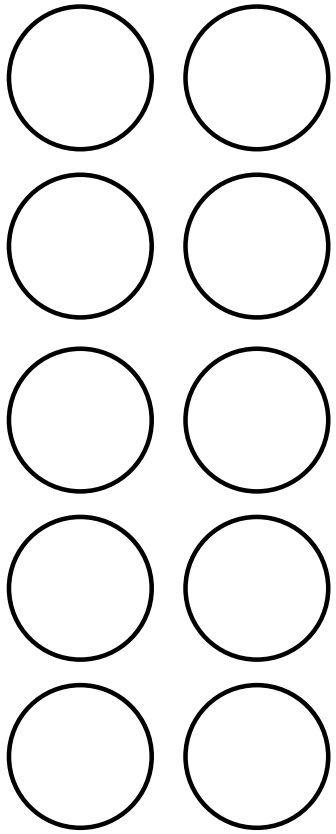

4+1= ☐

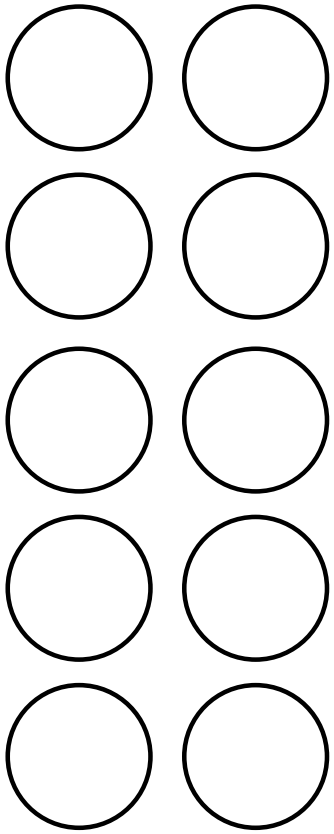

4+3= ☐

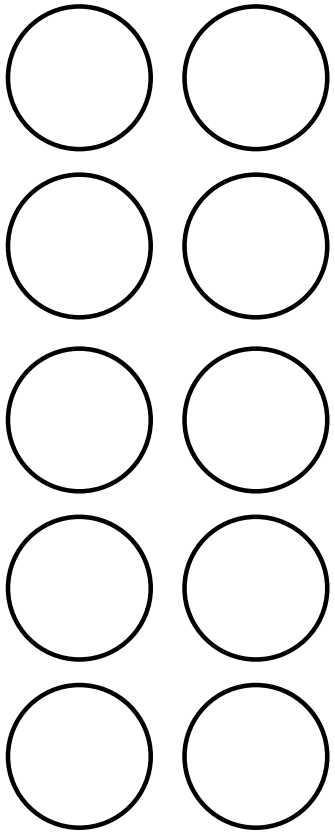

2+4= ☐

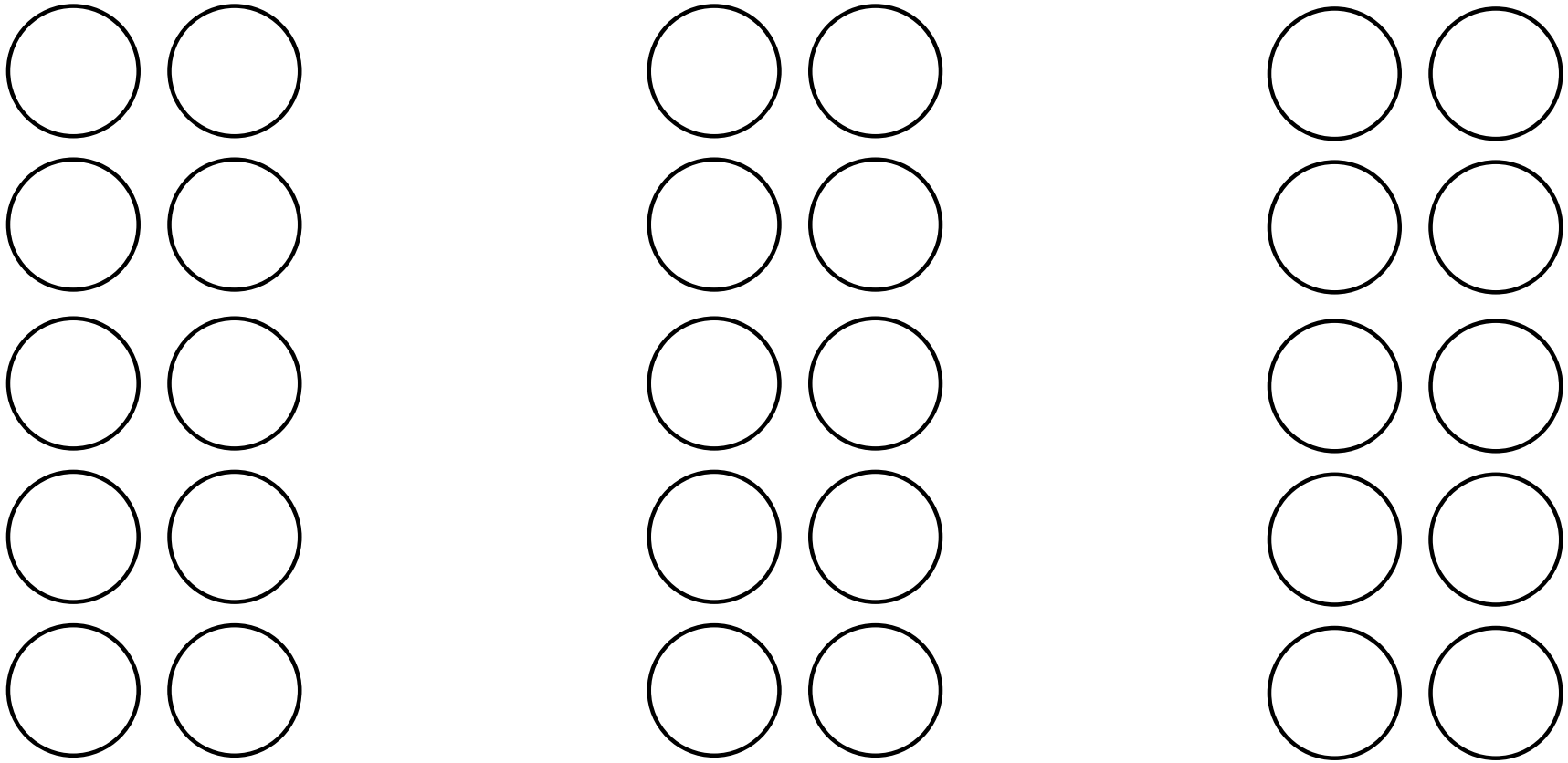

Pokoloruj koła i rozwiąż działania.

4+4= ☐ **6+3=** ☐ **5+1=** ☐

Pokoloruj koła i rozwiąż działania.

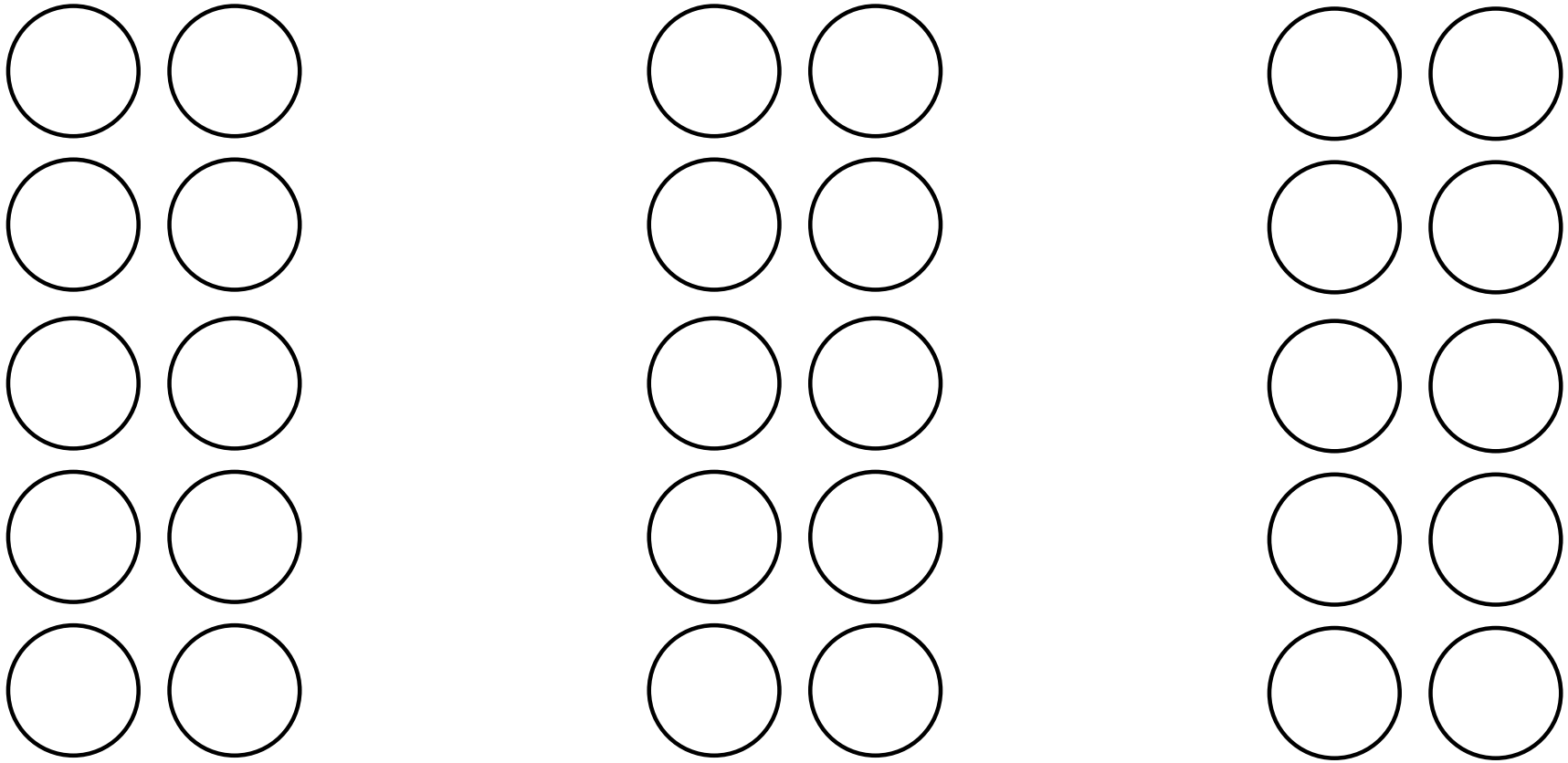

8+2= ☐ **6+2=** ☐ **5+5=** ☐

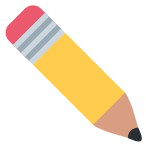
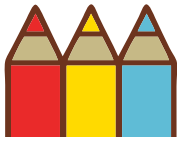

Pokoloruj koła i rozwiąż działania.

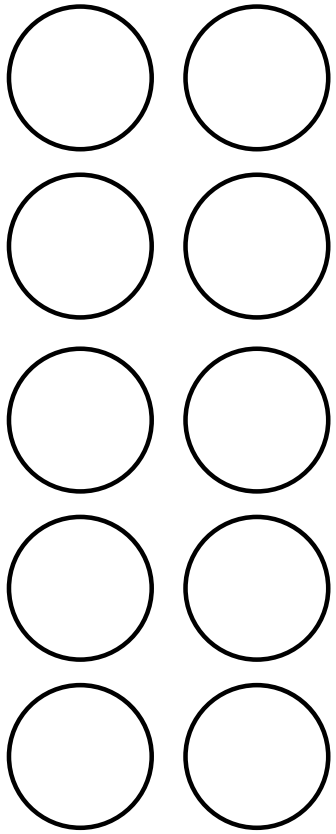

5+2=

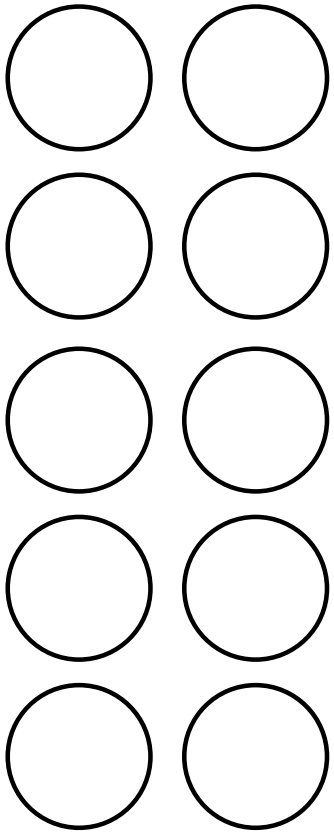

6+1=

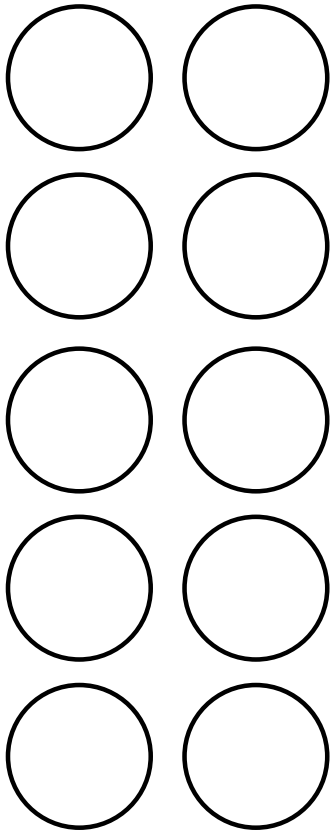

5+3=

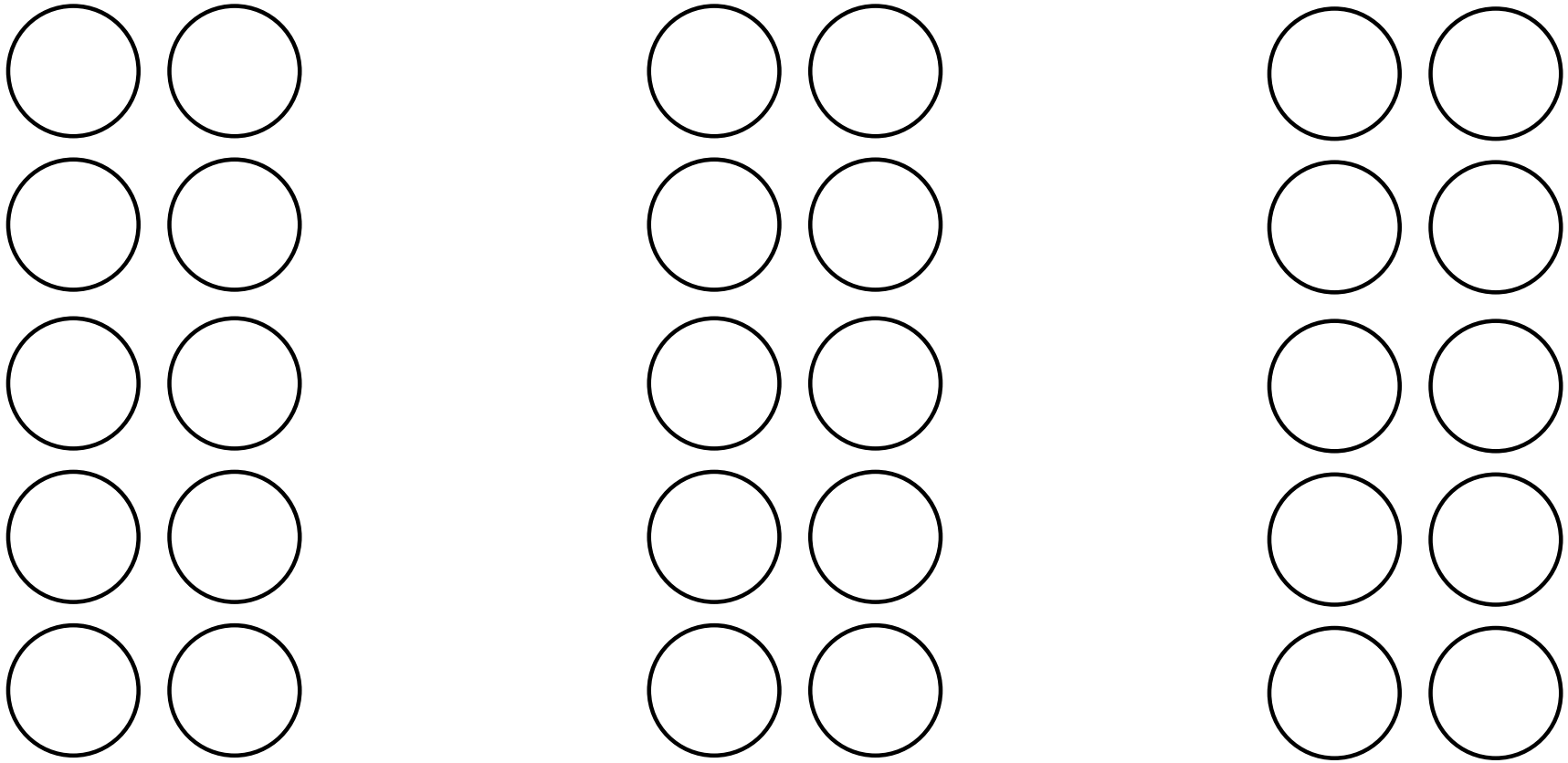

Pokoloruj koła i rozwiąż działania.

9+1= ☐ **2+7=** ☐ **7+1=** ☐